Pre-Calculus **Name** _____

Interval Notation Practice **Hour** _____

Problem number	Set Notation	Interval Notation	Graph	Word Description of Interval
1.	$\{x: x \leq 10\}$			
2.			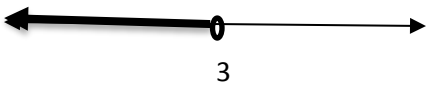	
3.		$(-\infty, 6)$		
4.				The length of the board is greater than $\frac{1}{2}$
5.	$\{x: 2 < x < 5\}$			

Problem number	Set Notation	Interval Notation	Graph	Word Description of Interval
6.		$[-12, -3]$		
7.			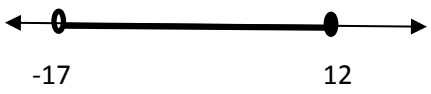	
8.				The numbers of candies must be more than 125 and no more than 150.
9.			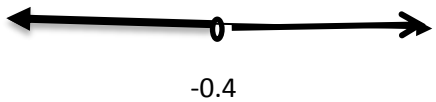	
10.				The domain is all real numbers except for -2 and 2.
11.	$\{x: x < -4 \text{ or } x \geq 3\}$			
12.		$[7,10) \cup (15, \infty)$		